Name: _____ Class: _____Date: _____

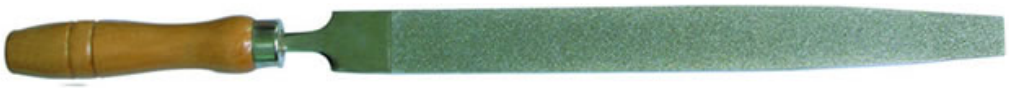

- **Answer the following questions based on the below figure:**

1. **Tool Name:** _____
2. **Tool Definition:** _____
3. **Tool Purpose:** _____
4. **The tool can be categorized according to:**
   - **a.** _____
   - **b.** _____
   - **c.** _____
   - **d.** _____
5. **Tool types:**
   - **1.** _____
   - **2.** _____
   - **3.** _____
   - **4.** _____
   - **5.** _____
   - **6.** _____
   - **7.** _____
   - **8.** _____

6.

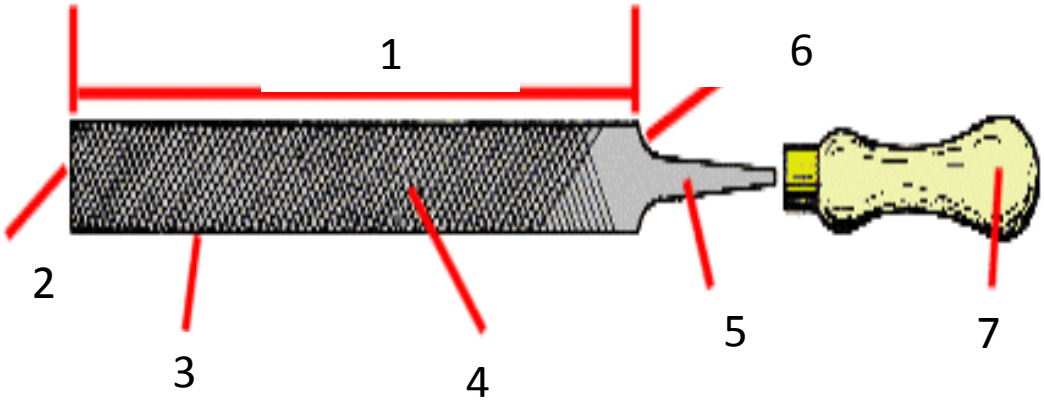

Label the main parts of the tool:

1. _____
2. _____
3. _____
4. _____
5. _____
6. _____
7. _____

- **Distiguish between the following files types:**

Picture	File Type (Name)	Common usages	Shape	Type of cut
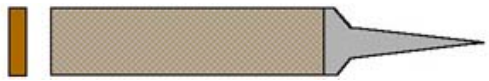				
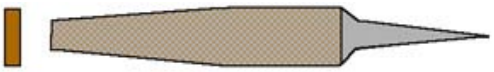				
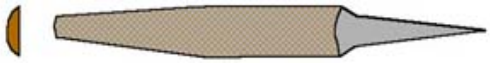				
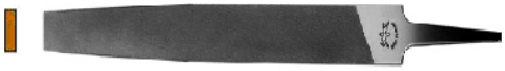				
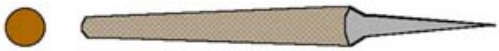				
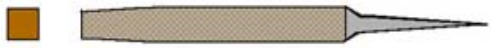				
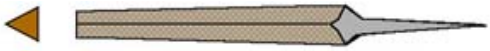				

Picture	File Type (Name)	Common usages	Shape	Type of cut
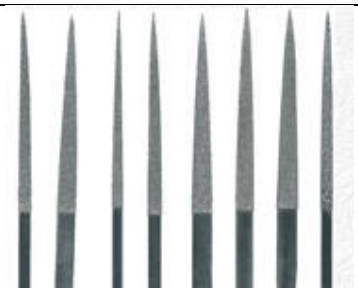				

- **Identify the file grade in the following pictures and their usages**

Picture	Grade type	usages
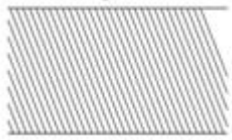		
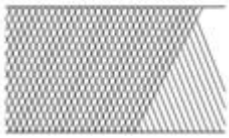		
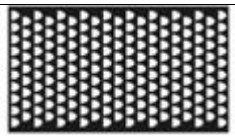		

- **Identify the cut pattern in the following pictures and their usages**

Picture	cut pattern type	usages
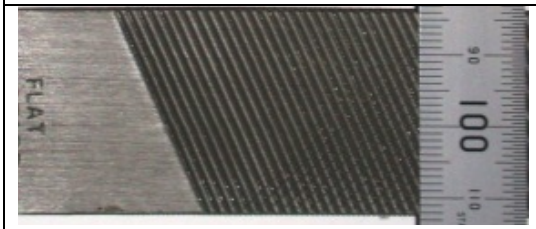		
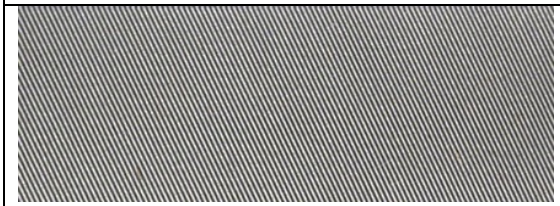		
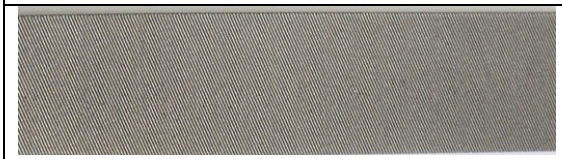		

- **Name the method of filing in the following pictures:**

Picture	Filiing Method
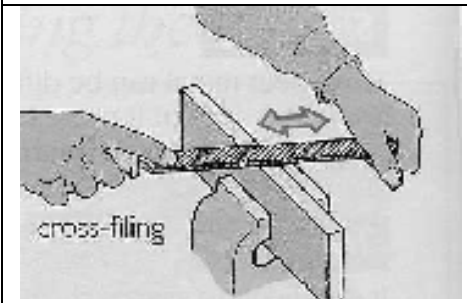	
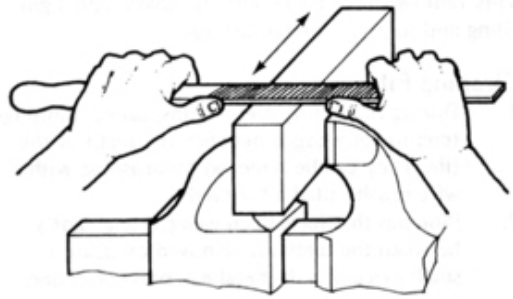	

- **Name the method of filing in the following pictures:**

Picture	Filiing Method
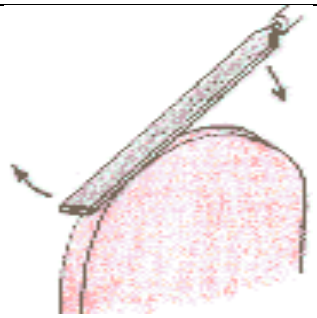	
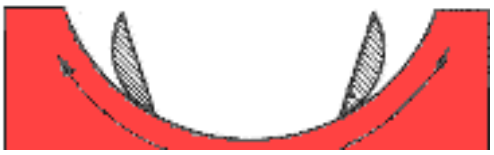	